Asha Students Achievement Test (2018 – 19) -- Maths

Student Name		Class	4		
School Name		Date			

1.

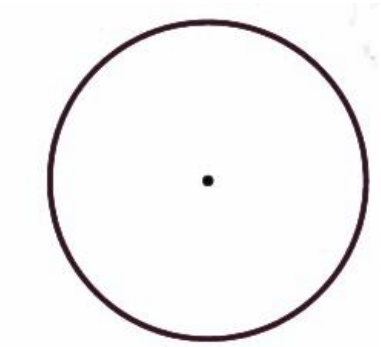

Draw the radius for the circle and measure it.

Radius _____cm

2.

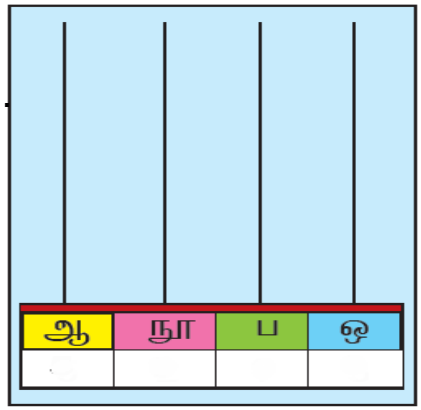

Read the number and draw beads in the Abacus. Then write the number name:

2458

Number name _____

3. **Write the short form**:

2000 + 800 + 40 + 6 = _____

5000 + 6 = _____

4. **Write in expanded form:**

4036 = _____ thousands + _____ hundreds + _____ tens + _____ones

5. **Fill in the ☐ with appropriate numbers:**

$$\begin{array}{r} 2\ \ 9 \\ +\ 1\ \ \square \\ \hline \square\ \ 4 \\ \hline \end{array}$$

6.

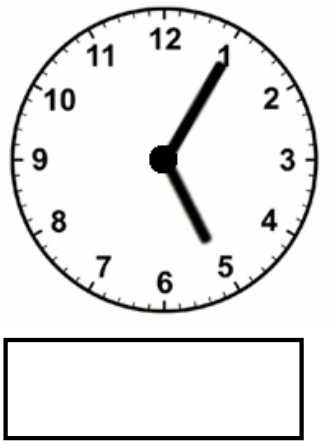

See the clock and write the time in the box:

7. Write the numbers in ascending and descending order: 253, 86, 94, 645

Ascending order: _____

Descending order: _____

8. Find the answers:

i) $3 \overline{)\,7\ 3\ 5}$

ii) $2\ 9\ 4 \times 6$

9.

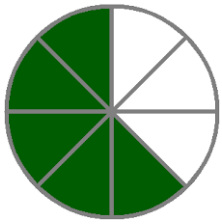

Write the fraction for the coloured part:

10. There are 12 biscuits in a box. How many biscuits are there in 7 boxes?

11.

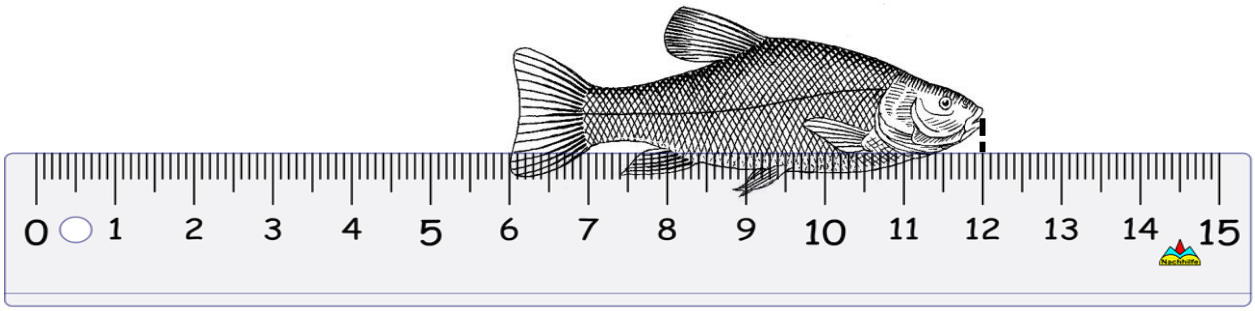

Look at the picture and find the length of the fish.

Fish length = _____ cm

12. Fill in the blanks:

i) 5 × _____ = 0

ii) 23 ÷ 23 = _____

iii) _____ × 11 = 11

iv) 1 × _____ = 47

v) 20 = 13 + _____

13. Sum of two numbers is 10. Find two ways of adding to get the sum 10.

_____ + _____ = 10 **_____ + _____ = 10**

14. Find the odd and even numbers among the given numbers: 162, 27, 3, 10

Odd numbers: _____

Even numbers: _____